GCE AS/A level

1202/01

GEOGRAPHY – G2
Changing Human Environments

P.M. MONDAY, 20 January 2014

1 hour 30 minutes

1202
010001

ADDITIONAL MATERIALS

In addition to this examination paper, you will need **one** 12 page answer book.

INSTRUCTIONS TO CANDIDATES

Use black ink or black ball-point pen.

Answer **all** questions.

Write your answers in the separate answer book provided.

Write your name, centre number and candidate number in the spaces at the top of the answer book.

INFORMATION FOR CANDIDATES

Each question carries **25** marks.

The number of marks is given in brackets at the end of each question or part-question.

You are reminded that assessment will take into account the quality of written communication used in your answers.

THIS PAPER REQUIRES THAT YOU MAKE THE FULLEST POSSIBLE USE OF APPROPRIATE EXAMPLES IN SUPPORT OF YOUR ANSWERS. SKETCH-MAPS AND DIAGRAMS SHOULD BE INCLUDED WHERE RELEVANT.

© WJEC CBAC Ltd.

G2 – CHANGING HUMAN ENVIRONMENTS

Answer **all** *questions.*

Make the fullest possible use of examples in support of your answers.

Figure 1: Percentage of ethnic groups in selected areas of the UK, 2009

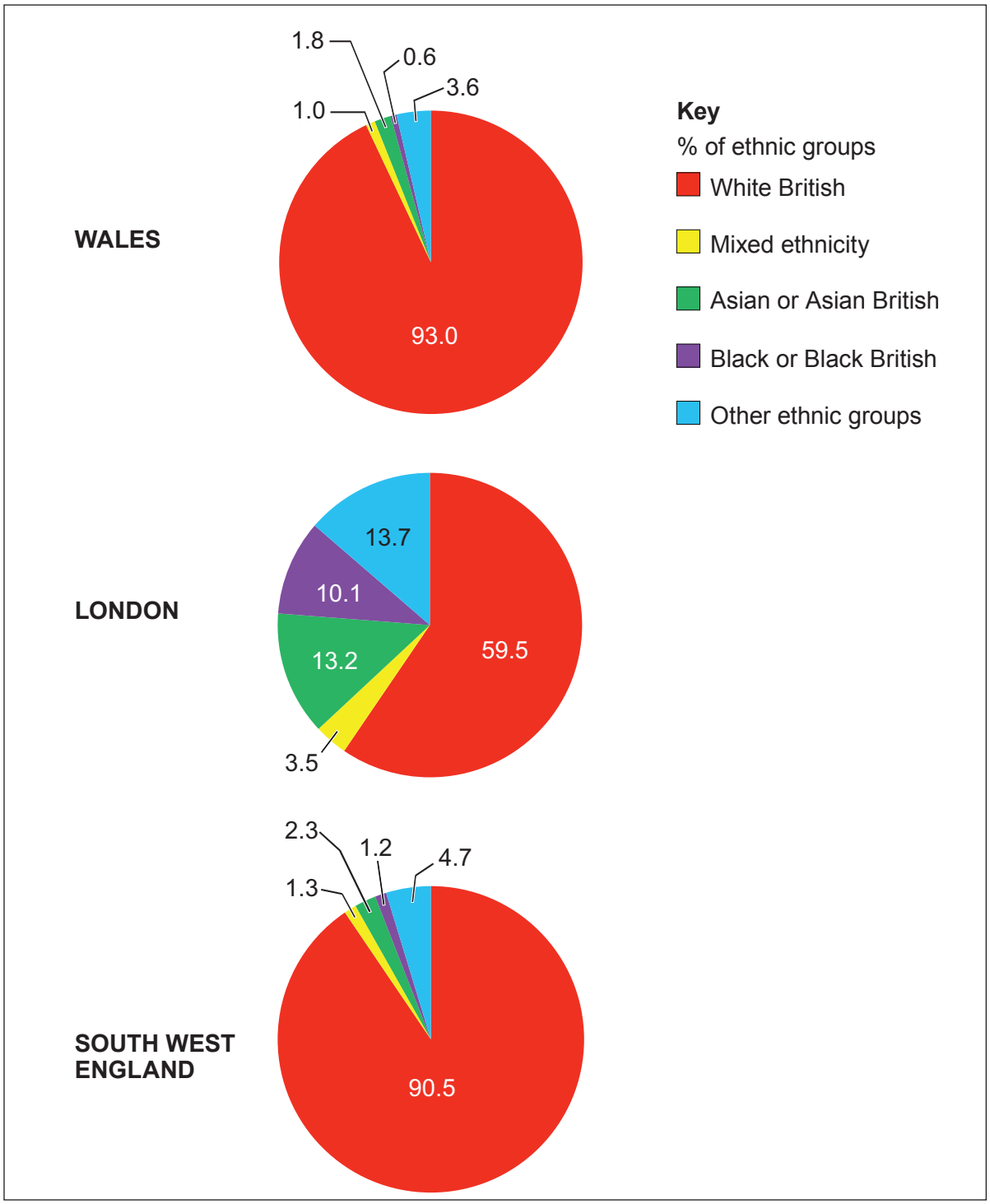

Source: adapted from Office for National Statistics

1. *(a)* Use **Figure 1** to describe the percentages of ethnic groups in selected areas of the UK. [5]

(b) Outline some of the consequences for countries with developed economies of inflows of refugees and asylum seekers. [10]

(c) Discuss the impacts of changing gender structures in the population of **one or more** countries. [10]

1202
010003

Figure 2: Ground floor plans of a section of a UK city's High Street in 1967 and in 2013

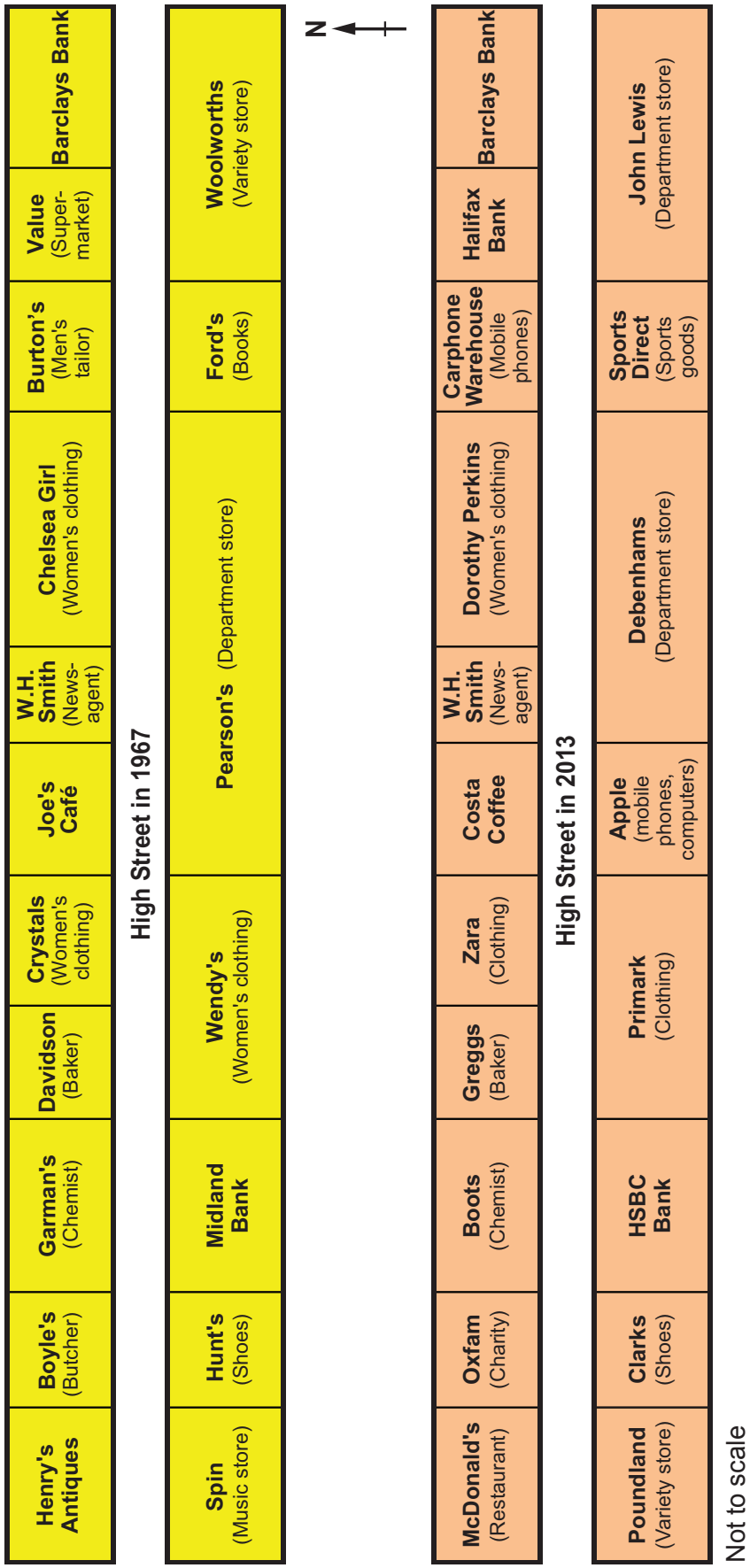

2. *(a)* Use **Figure 2** to describe changes in the High Street from 1967 to 2013. [5]

(b) Outline some of the issues faced in **one or more** CBDs. [10]

(c) Evaluate the impacts of changes in the rural-urban fringe. [10]

Figure 3: Environmental quality survey (EQS) scores at three suburban locations

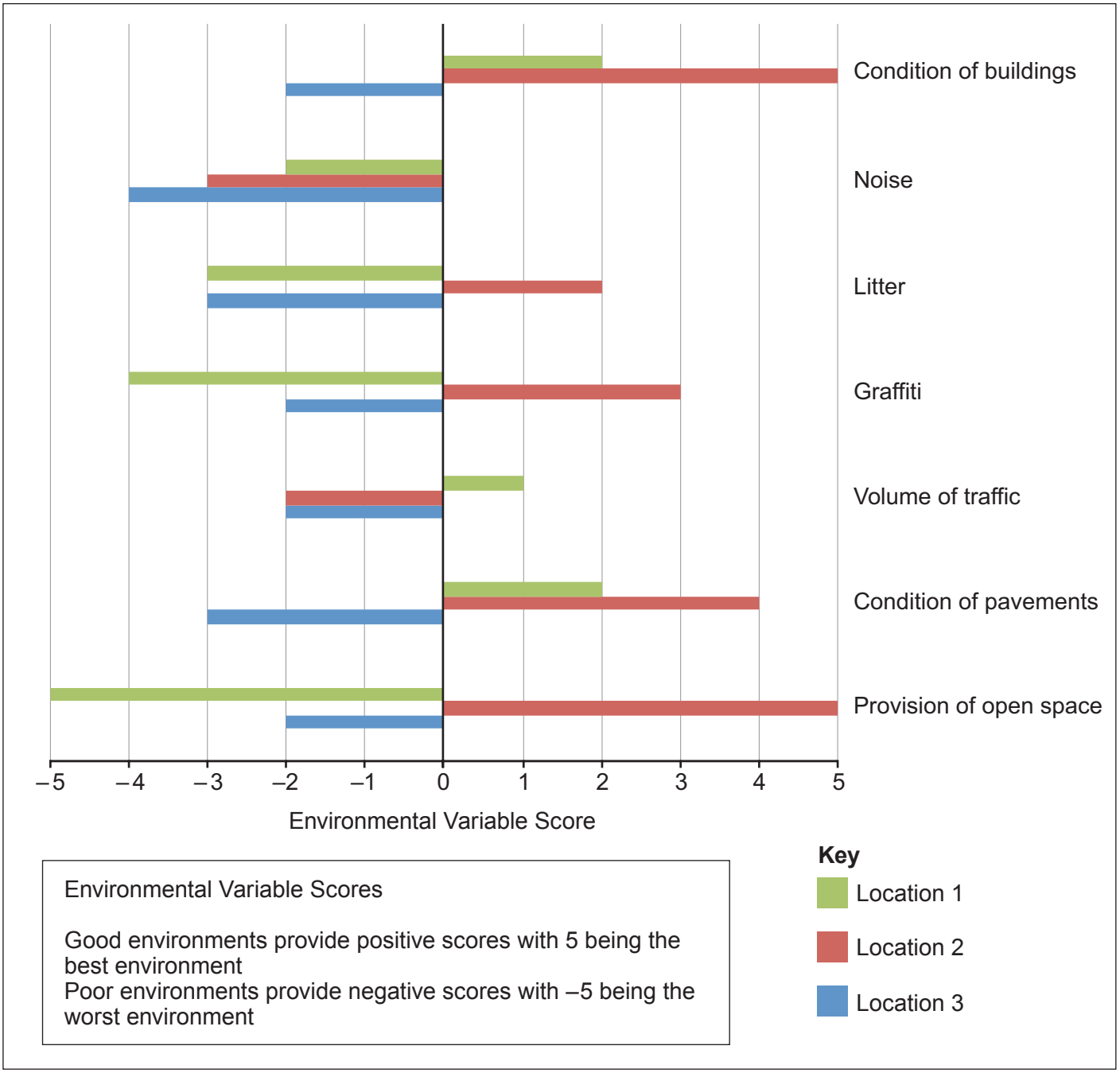

3. *(a)* Use **Figure 3** to describe the results of the environmental quality survey. [7]

(b) Outline the advantages and disadvantages of **one** method of sampling used when studying a human environment. [8]

(c) Outline ways in which you presented data in your investigation into a changing human environment.

You should state clearly the question that you have investigated. [10]

END OF PAPER